Chapter 5 - Natural Vegetation and Wildlife

INDIA: Natural Vegetation

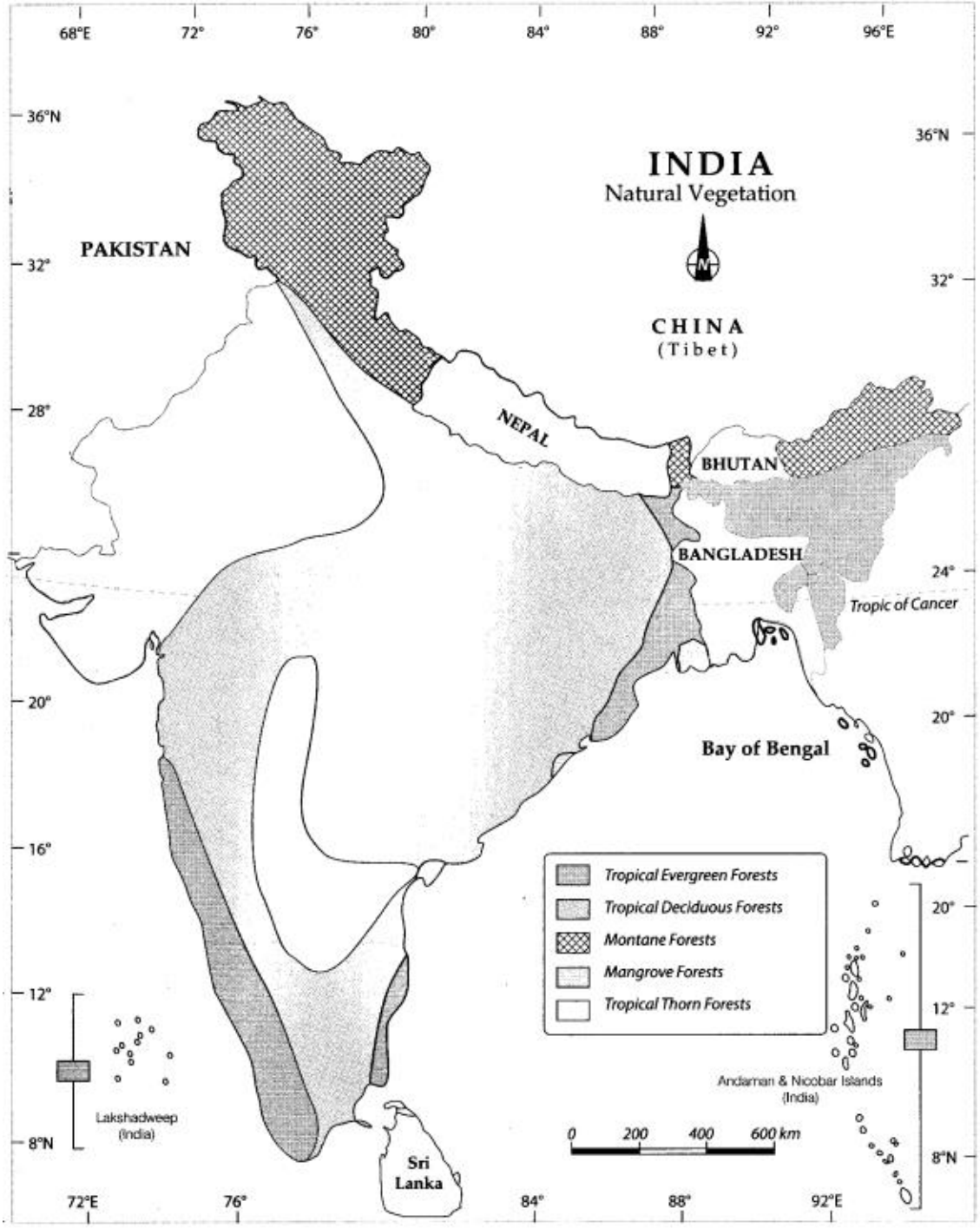

Natural vegetation in India includes Tropical Evergreen Forests, Tropical Deciduous Forests, Montane Forests, Mangrove Forests and Tropical Thorn Forests. This map shows the natural vegetation of India.

Question 1.

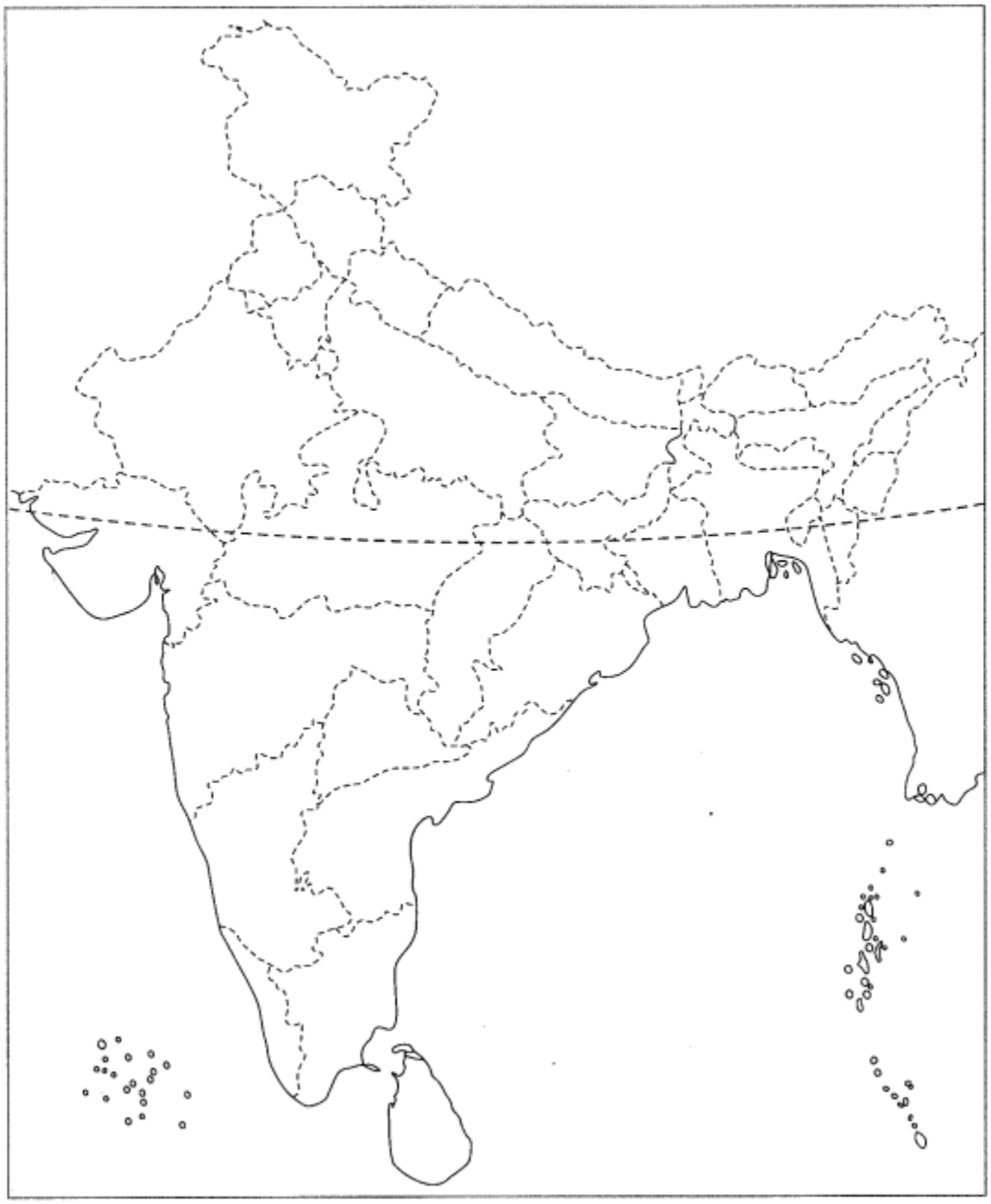

Locate and label the following items on the given map
1 Tropical Evergreen Forests
2 Montane Forests
3 Tropical Thorn Forests

Answer:

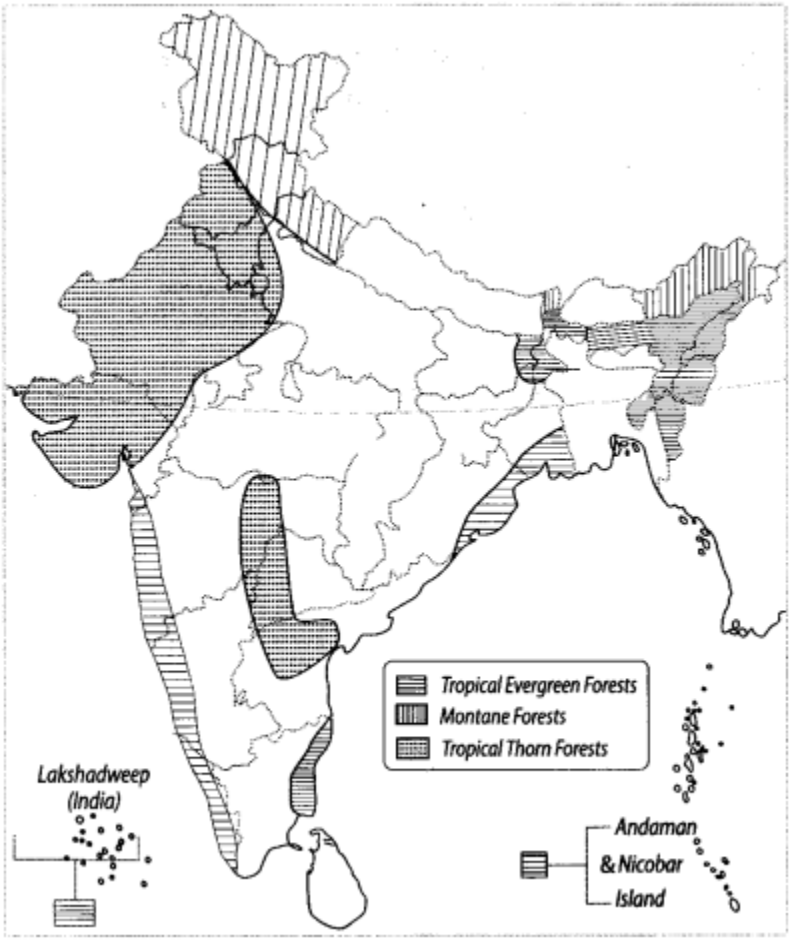

Question 2.

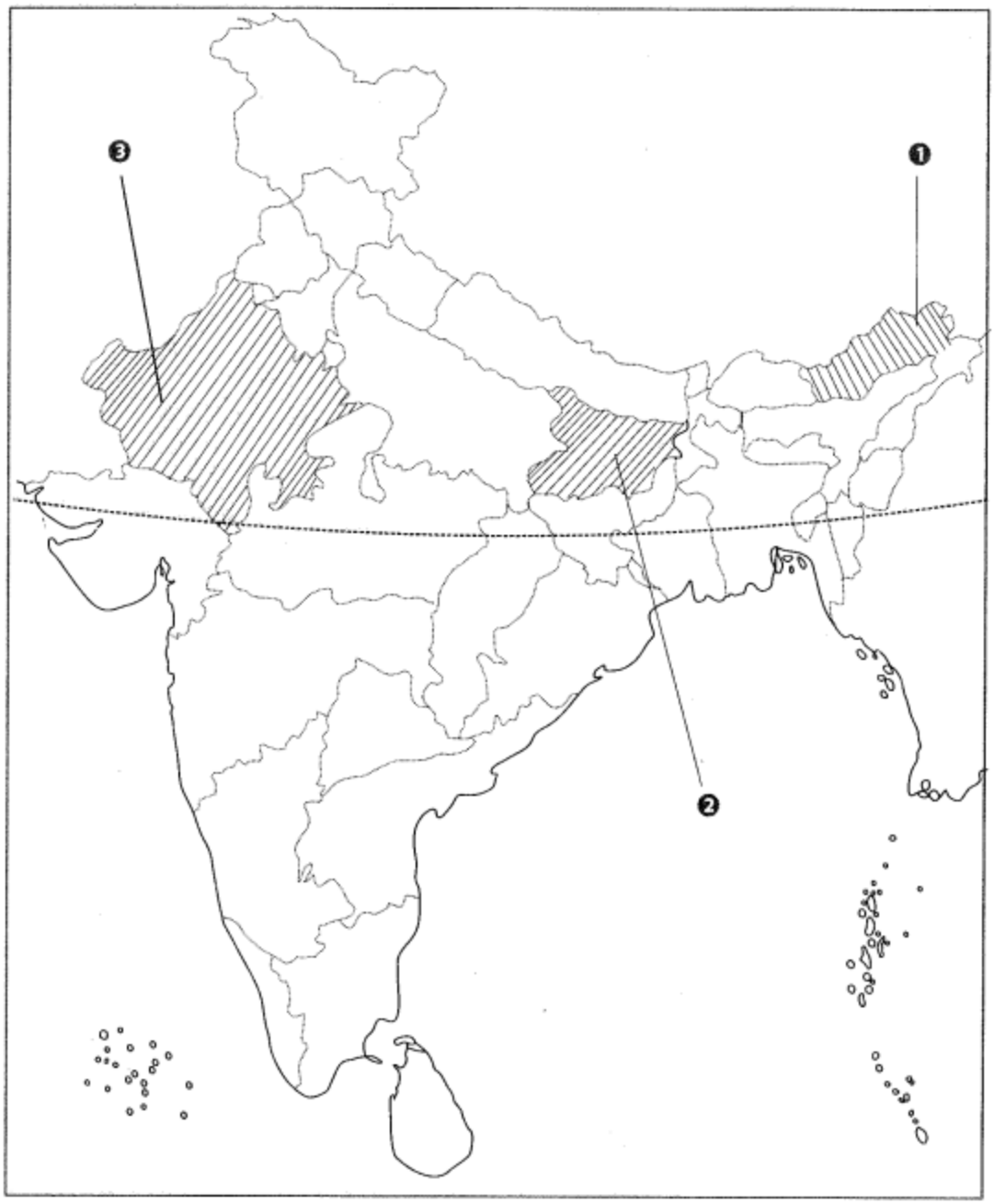

Features are marked by numbers in the given political map of India, Identify these features with the help of the following information and write their correct names on the lines marked in the map.
1 A type of vegetation
2 A type of vegetation
3 A type of vegetation

Answer:

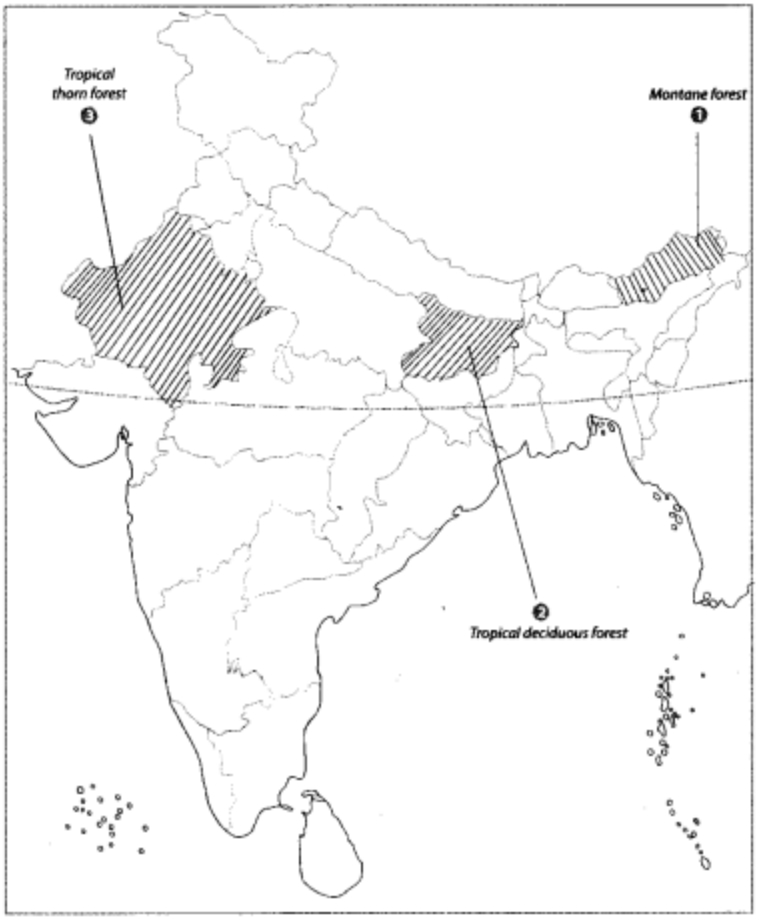

INDIA: Wildlife Sanctuaries, Bird Sanctuaries and National Parks

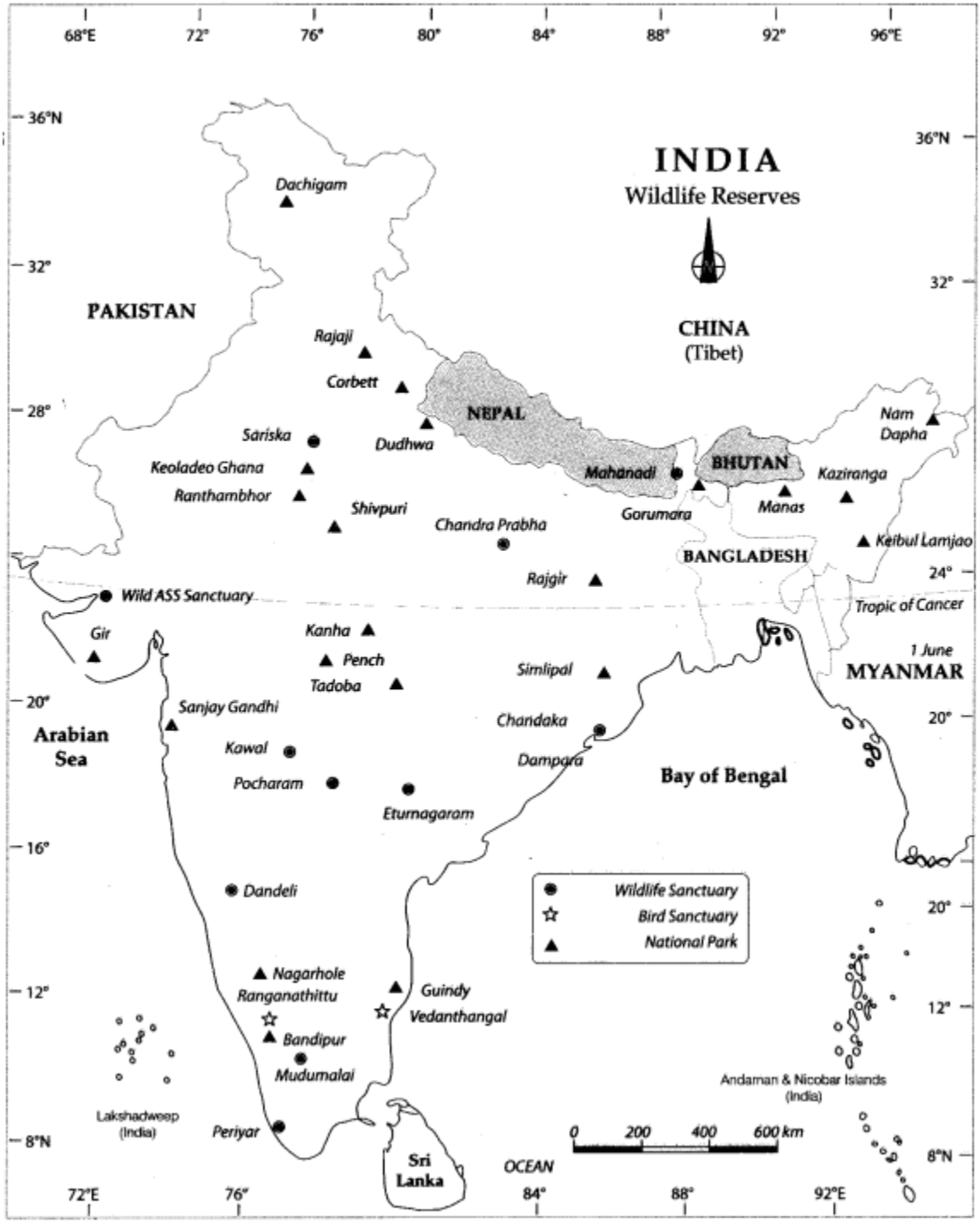

India is home to several fabulous wildlife sanctuaries, bird sanctuaries and national parks, which makes this country a nature lover's paradise. The map shows the major

wildlife sanctuaries, bird sanctuaries and national parks of India.

Question 3.

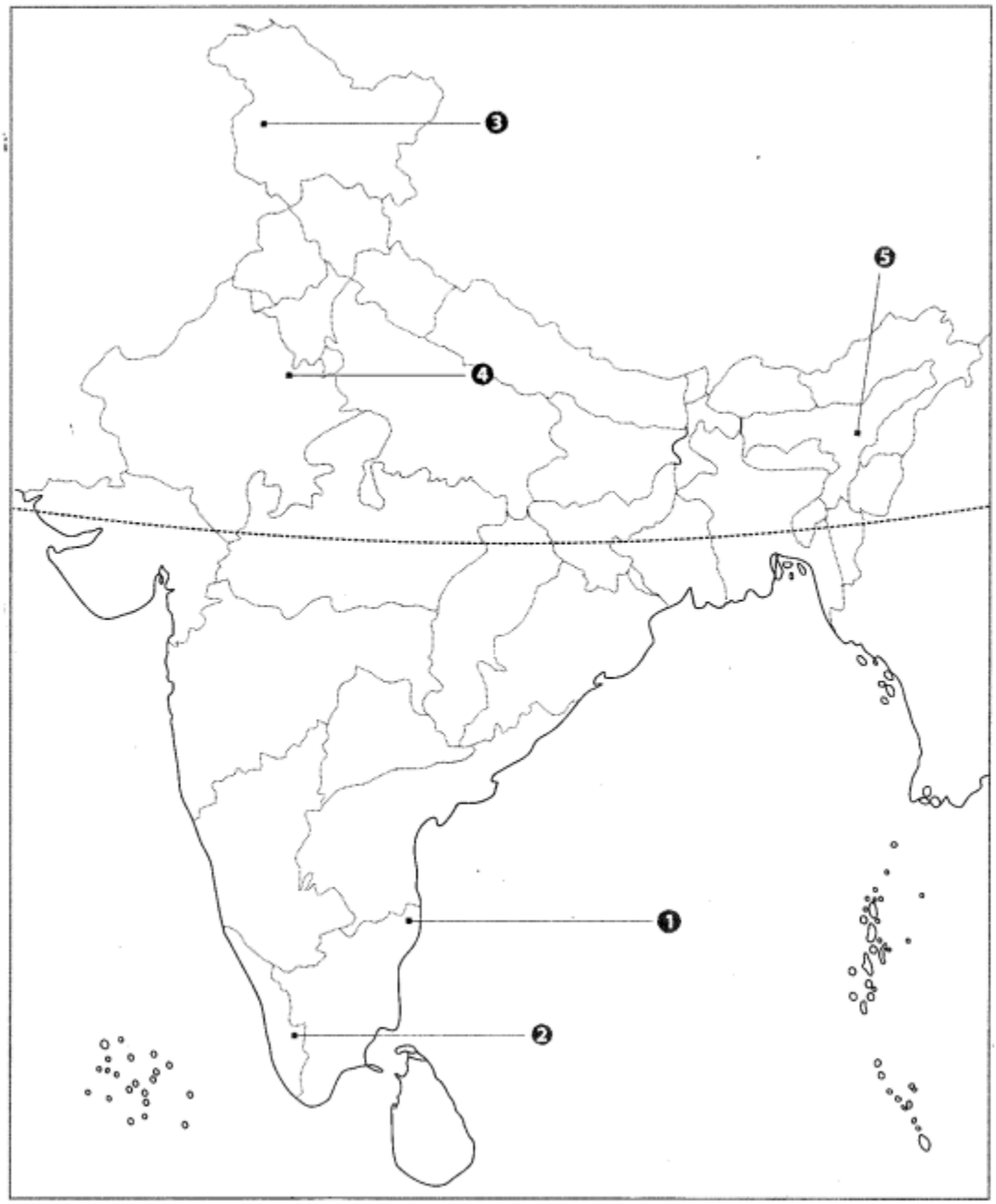

Features are marked by numbers in the given political map of India. Identify these features with the help of the following information and write their correct names on the lines marked in the map.
1 A bird sanctuary in Tamil Nadu.

2 A wildlife sanctuary in Kerala.
3 A national park in Jammu and Kashmir.
4 A wildlife sanctuary in Rajasthan.
5 A national park in Asom.

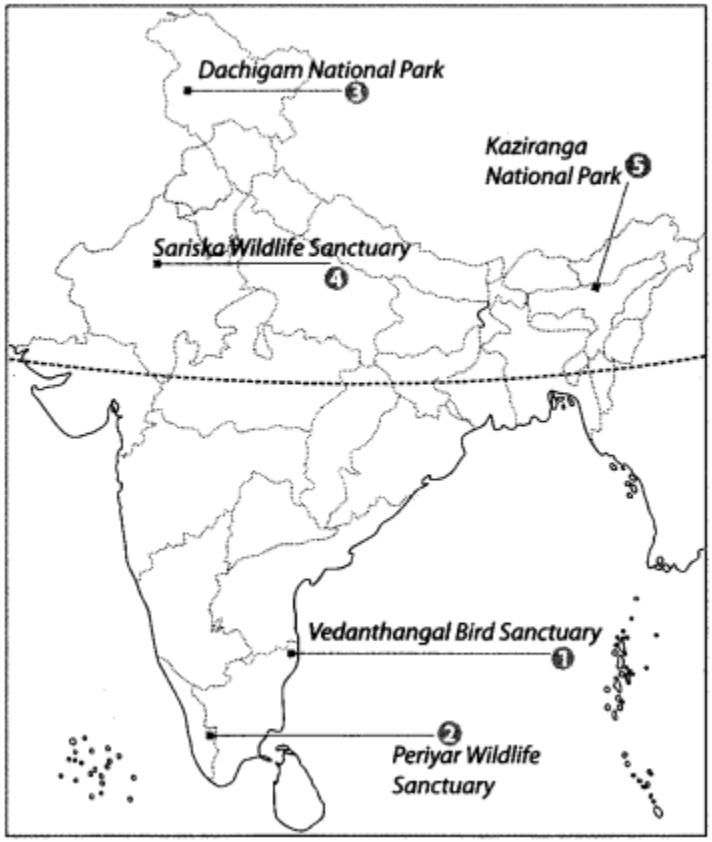

Answer:
1. Vedanthangal Bird Sanctuary
2. Periyar Wildkfe Sanctuary
3. Dachigam National Park
4. Sariska Wildlife Sanctuary

5. Kaziranga National Park

Question 4.

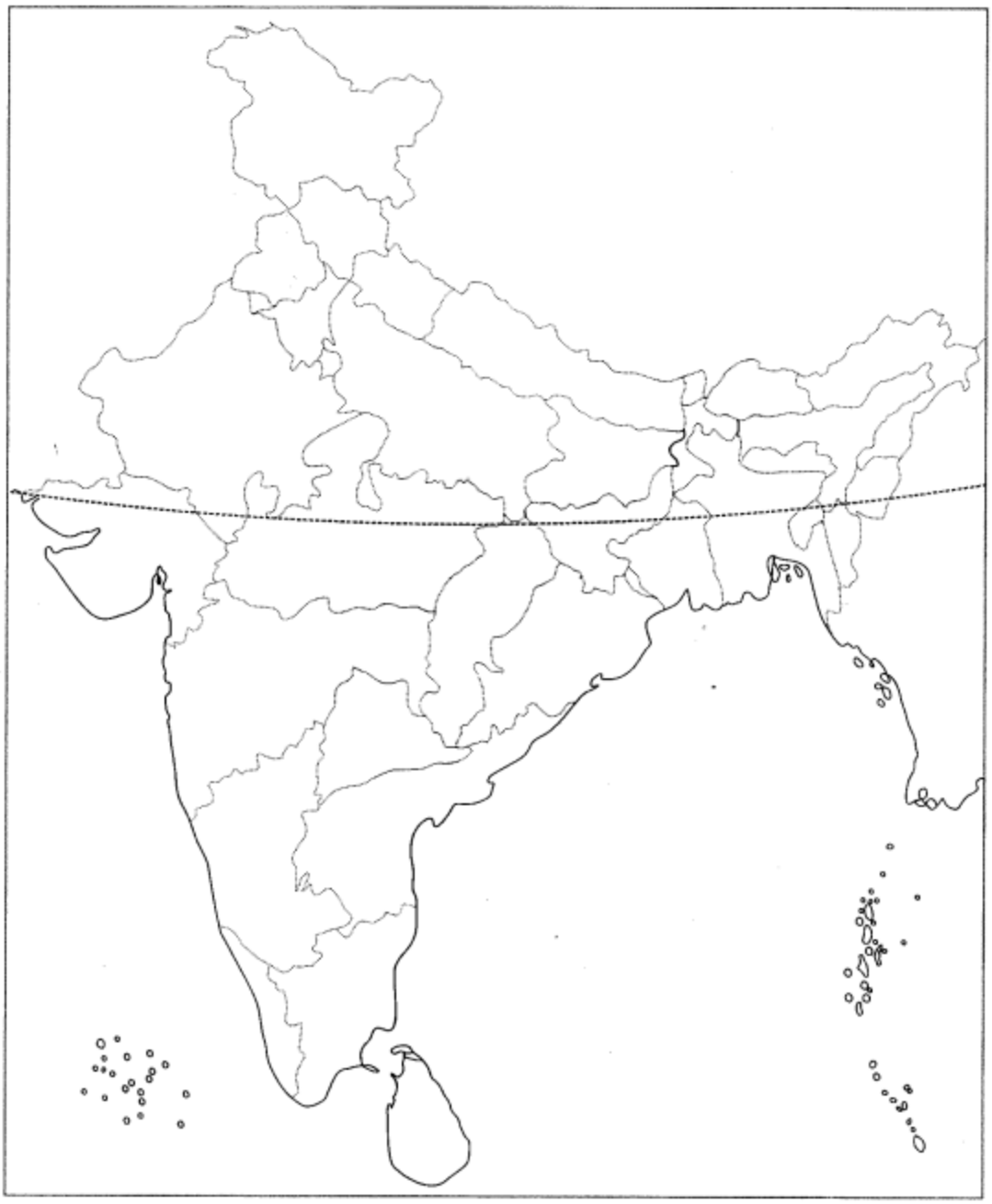

Locate and label the following items on the given map
1 Ranganathittu Bird Sanctuary.
2 Mudumalai Wildlife Sanctuary.
3 Rajaji National Park
4 Bandipur National Park.
5 Sunderban National Park.

Answer:

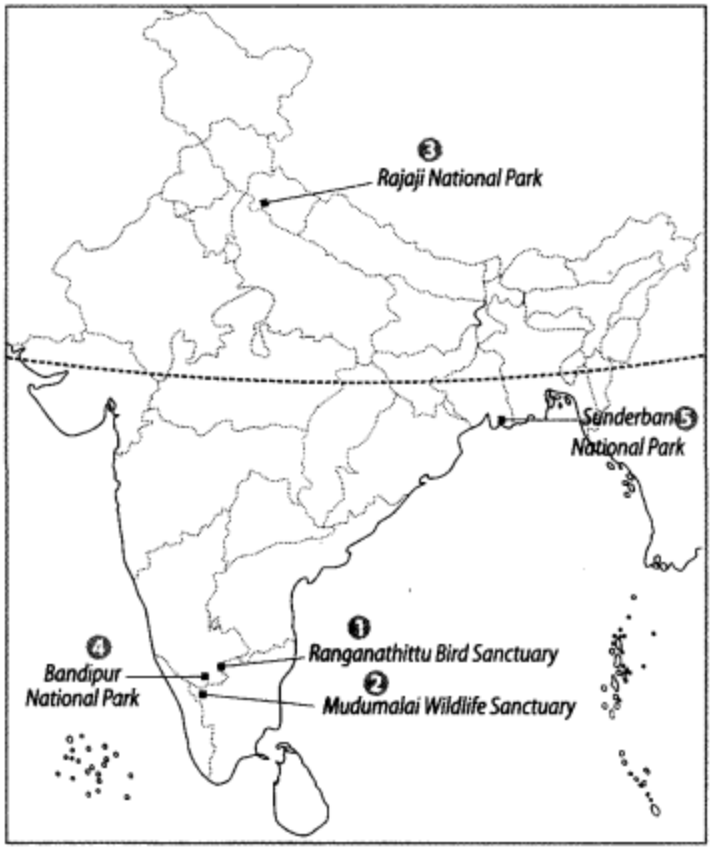

Question 5.

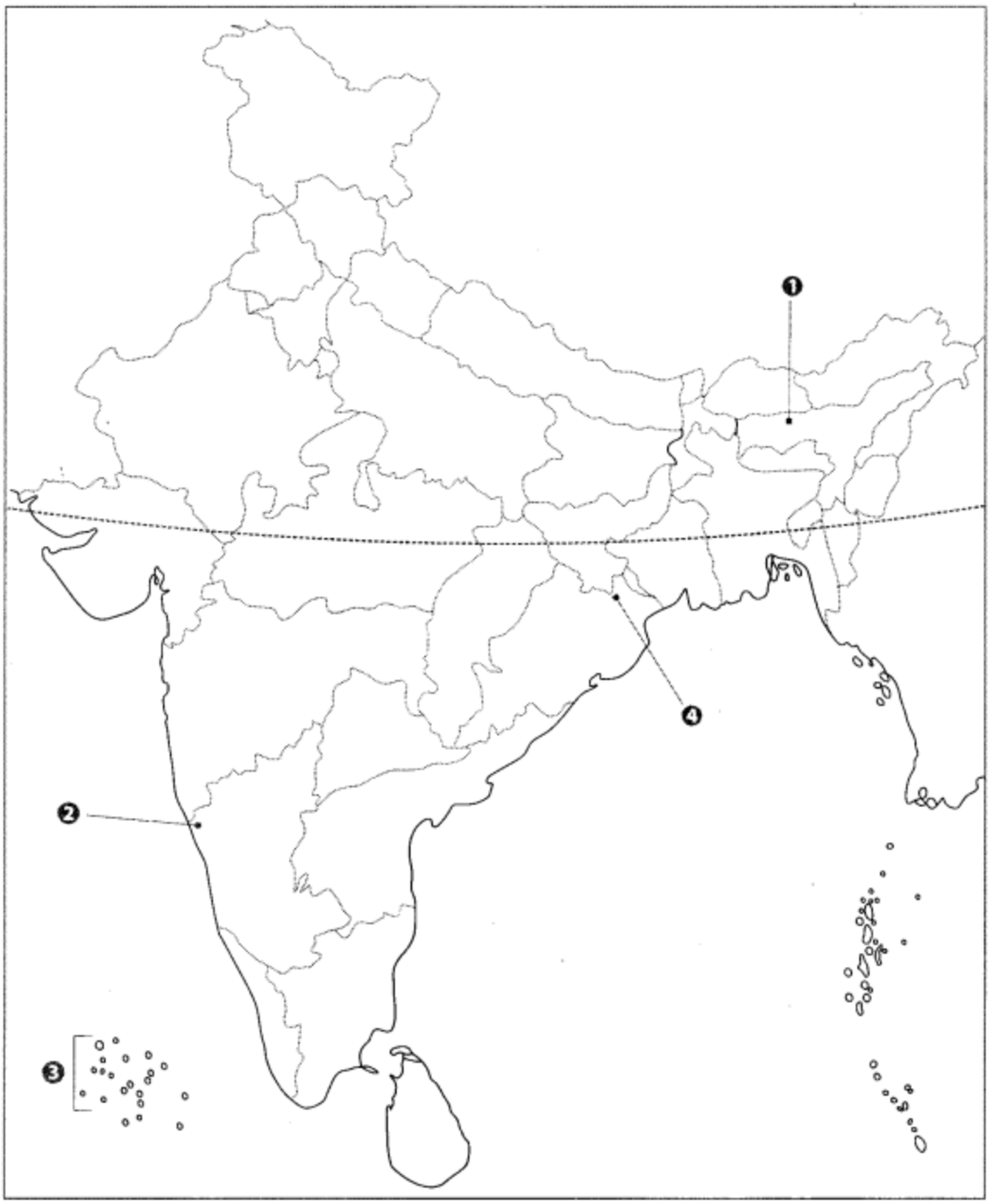

Features are Marked by numbers in the political map of India. Identify these features with the help oĺ the following information and write their correct names on the lines marked in the map.
1 A National Park.
2 A Wildlife Sanctuary.
3 The least populous Linion Territory of India.
4 National Park in Odisha.

Answer:

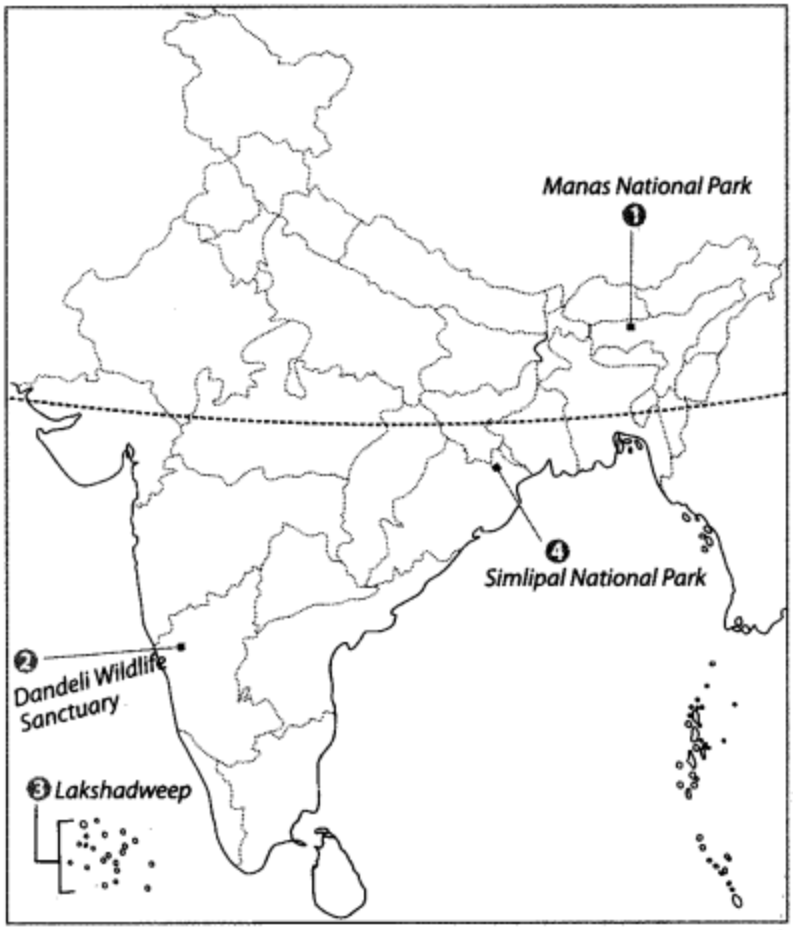

Question 6.

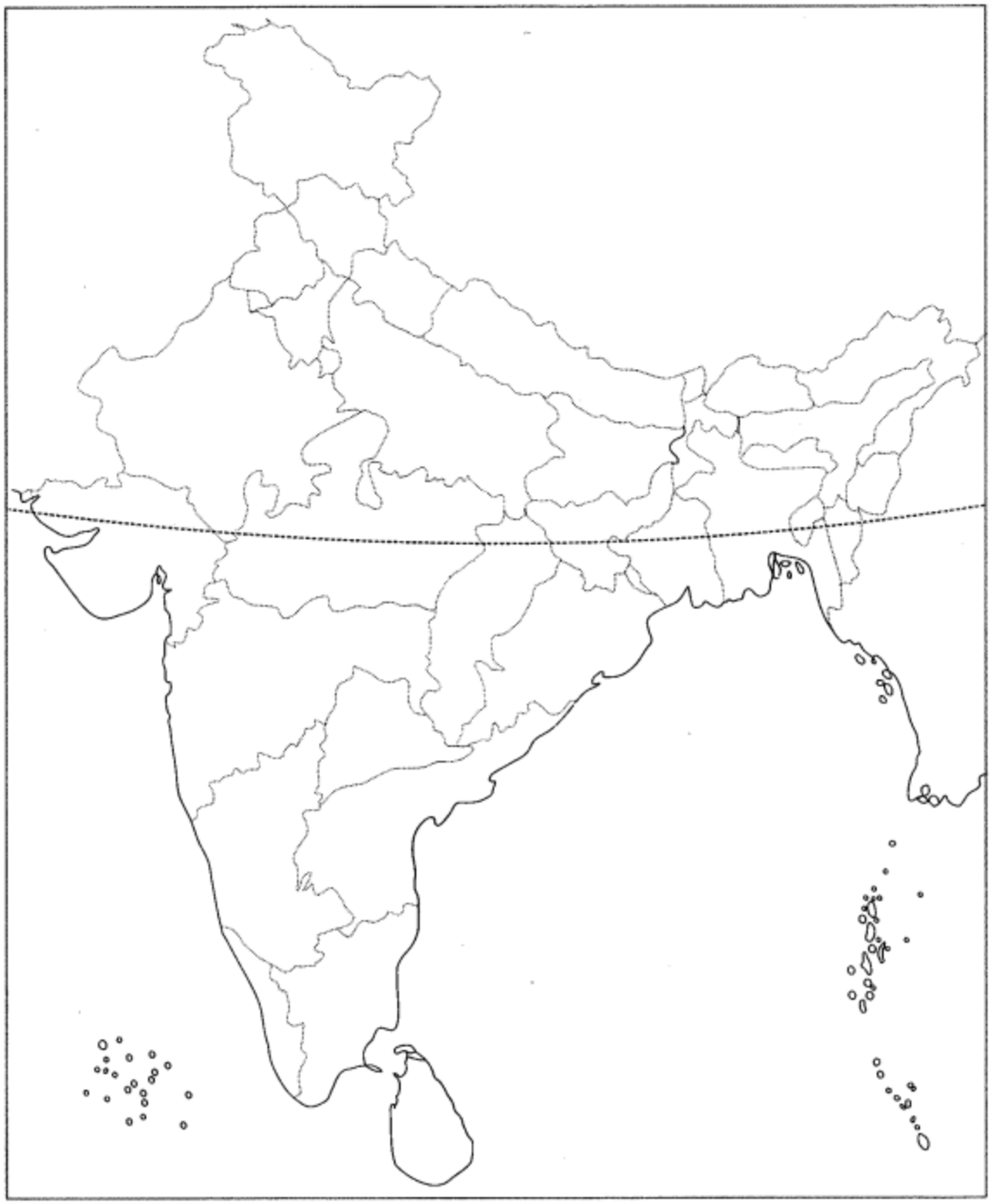

Locate and label the following items on the given map with appropriate symbols.
1 The State having the highest literacy rate.
2 Shivpuri National Park
3 The State having the lowest literacy rate
4 Kanha National Park

Answer:

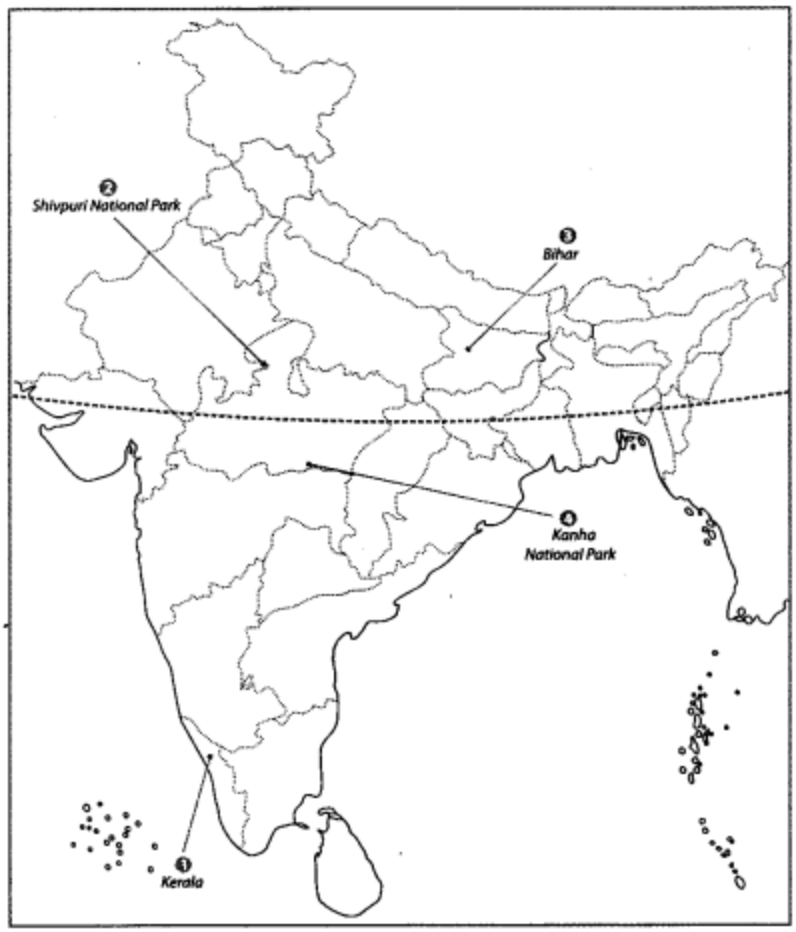
2
Shivpuri National Park
3
Bihar
4
Kanha
National Park
1
Kerala